Opdracht

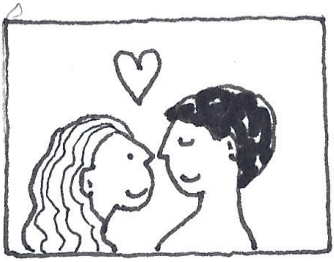

Welke tekening hoort bij welke scheppingsdag? Zoek de juiste dag bij het cijfer en trek een lijntje.

1

2

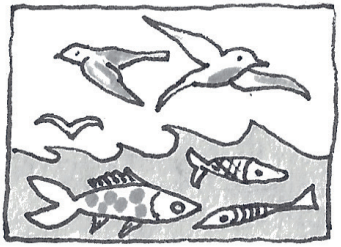

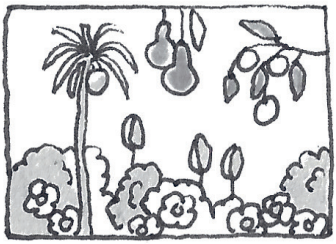

3

4

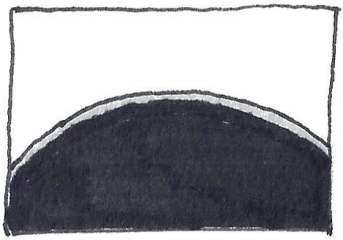

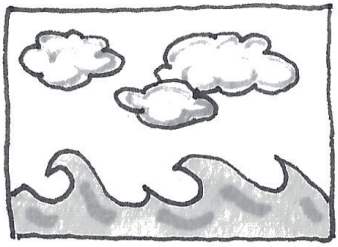

5

6

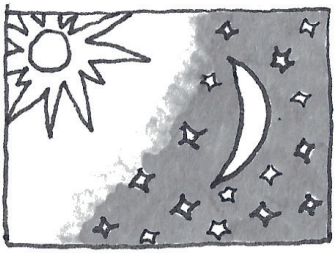